Pack 2 Week 1 Answers:

Day 2:

Reading: Custard the Dragon pg 4

1. The cat is black.
2. He has sharp teeth, spikes on the top, scales, a mouth like a fire place, a chimney nose and daggers for claws.
3. He breaths fire.
4. So that it rhymes with Belinda.
5. Because a dangerous pirate had just climbed through the window.
6. She hugged him which shows she loves him and is proud of him.
7. He is proud of himself and feels brave when protecting Belinda.

Arithmetic: Sheet 2

1 16,829 + 7,185 = 24 014

2 12,772 + 25,991 = 38,763

3 352 x 6 = 2112

4 42,185 - 6,542 = 35643

5 1252 ÷ 4 = 313

6 308 x 5 = 1540

7 Round 245,152 to the nearest ten thousand.

245,000

8 Round 245,152 to the nearest ten.

245,150

9 785,985 + 200

786 185

10 102,723 - 20,000

82723

1

Th	H	T	O
1,000 1,000 1,000 1,000 1,000 1,000 1,000	100 100 100	10	1 1 1 1 1

Complete the subtractions.

a)

	7	3	1	5
–	2	1	0	4
	5	2	1	1

b)

	7	~~5~~ 3	1	5
–	3	2	4	1
	4	0	7	4

c)

	~~7~~ 6	~~3~~ 1	1	5
–	5	4	2	0
	1	8	9	5

2 Complete the calculations.

a)

	8	4	3	4
–	2	1	0	4
	6	3	3	0

b)

	£	8	8	2	0	0
–	£		6	1	0	0
	£	8	2	1	0	0

Maths: Subtraction

c)

	3	4	6	8	2
–	1	9	0	2	4
	2	7	8	0	8

d)

	3	4	5	2	0
–			6	7	9
	3	3	8	4	1

3 A family has £22,658 in the bank.

They spend £3,600 on a holiday.

How much money do they have left?

£19,058

4 It is 10,553 miles from London to Sydney.

It is 9,929 miles from New York to Sydney.

How much further away is Sydney from London than from New York?

624 miles

5 Complete the models.

a)

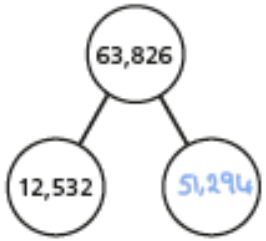

b)

23,000		
12,365	4,017	6,618

6 Mr Hall has written these subtractions on the board.

45,541 – 25,865 68,945 – 34,758

Rosie's workings

2	5	8	6	5
– 4	5	5	4	1
2	0	3	2	4

Whitney's workings

6	8	9	4	5
– 3	4	7	5	8
3	4	2	1	3

Explain the mistakes that Rosie and Whitney have made.

7 Complete the subtractions.

a) 10,004 – 9,995 = 9

b) 10,000 – 6,727 = 3,273

c) 15,923 – 9,998 = 5,925

How did you work this out?

Is there another method you could use?

8 Teddy and Jack are playing a computer game.

Teddy scores 55,890 points.

Jack scores 36,475 points fewer than Teddy.

How many points does Jack score? 19,415

How many points do they have altogether? 75,305

9 Here are some digit cards.

1	5	8	9

Ron makes a 4-digit number with the cards.

Eva makes a 4-digit number with the cards.

The difference between their numbers is between 1,000 and 3,000

What numbers could Ron and Eva have made?

E.g. 8591 and 9815

SPaG: Day 2 Questions

5 Choose words to show that the order of the sentences below is correct. You can use a combination of **conjunctions**, **prepositions** and **adverbs** to express time. (The first one has been done for you.)

First ..... he put the tea bag in the mug and boiled the water.

Next ..... he poured the boiling water in the mug.

When ..... the tea had brewed he took out the tea bag.

Finally ..... he added milk and sugar to taste.

(Award 2 marks for 3 appropriate choices. Award 1 mark at teacher's discretion. Answers may vary.)

6 Use the **possessive pronouns** in the box to complete the sentences below.

yours	mine	theirs

Arthur took my pen even though he knew it was ..... mine. .....

Zoe and Ayesha said that the cat was ..... theirs. .....

I found this scarf on the playground. I think it is ..... yours. .....

(Award 1 mark for all 3 correct.)

7 The sentences below are written in the **present tense**. Write the **past tense** of the **verbs** on the dotted lines.

I give chocolates to my mum on her birthday.

gave .....

We sleep in our caravan.

slept .....

(Award 2 marks for 2 correct. Award 1 mark for 1 correct.)